# Let's Talk About Money

By: Arianna, Shelby, and Ashley

# GOALS:

**Our Standard: AR. Math.Content.2.MD.C.8**

Solve word problems involving dollar bills, quarters, dimes, nickels, and pennies, using $ and ¢ symbols Appropriately

## Today we are going to talk about...

- Coins and their value
- How to add money
- How to subtract money
- How to make a dollar using different coins

SLIDESMANIA.COM

# What do We Know?

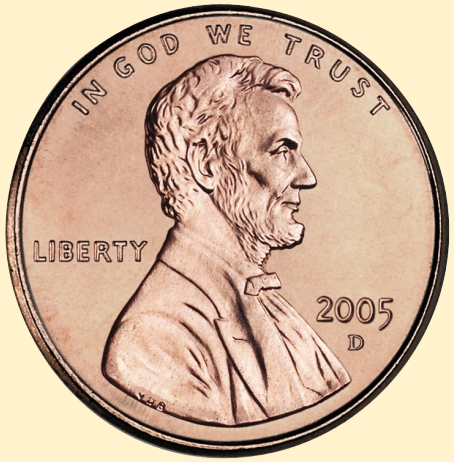

Penny

1 cent

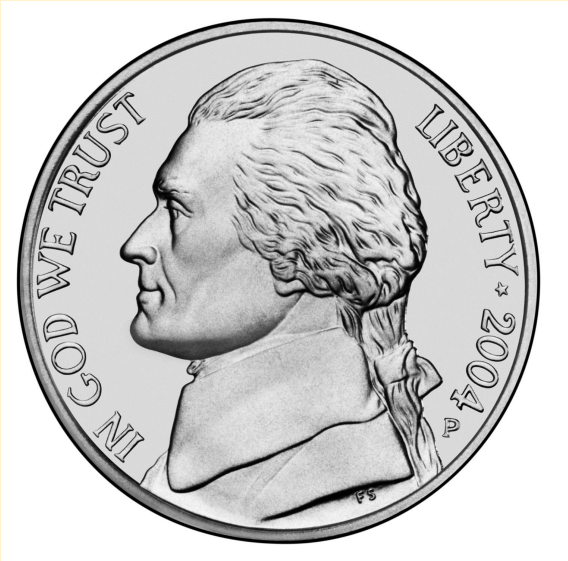

Nickel

5 cents

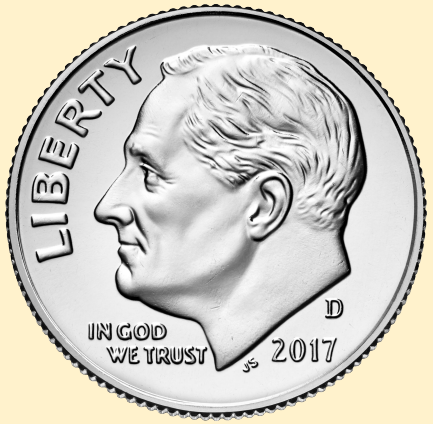

Dime

10 cents

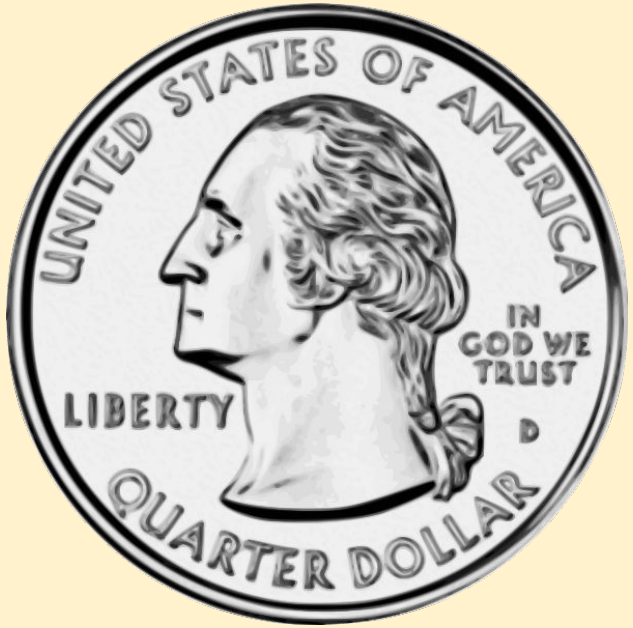

Quarter

25 cents

SLIDESMANIA.COM

$

**Dollar Sign**

¢

**Cent Sign**

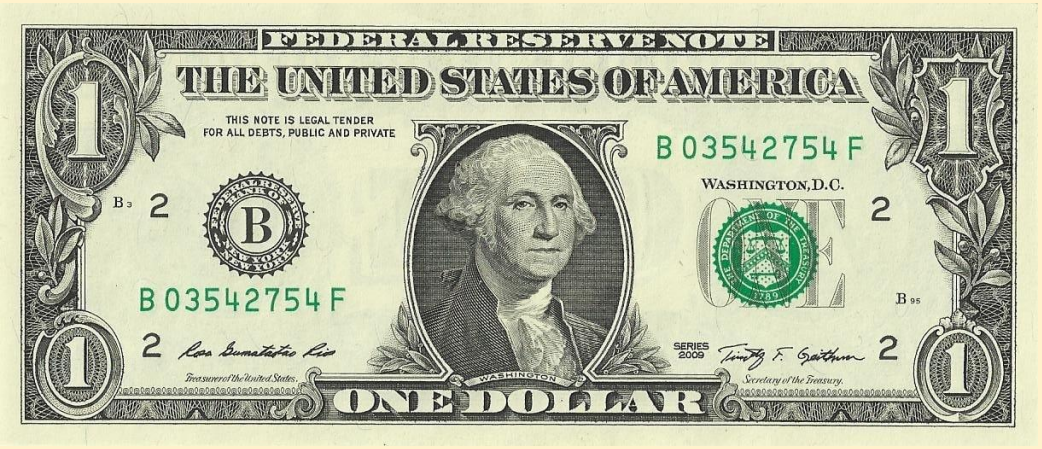

**How many cents are in a dollar?**

**100 cents**

SLIDESMANIA.COM

# Practice...

# How Much money is there?

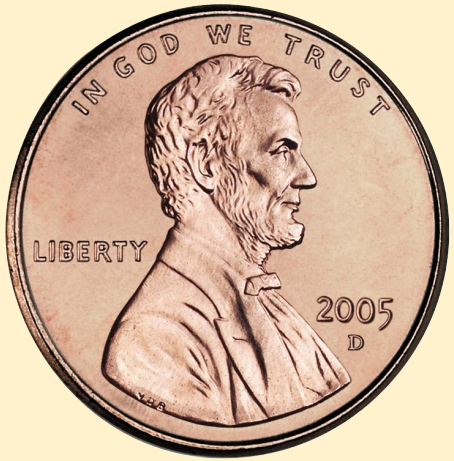


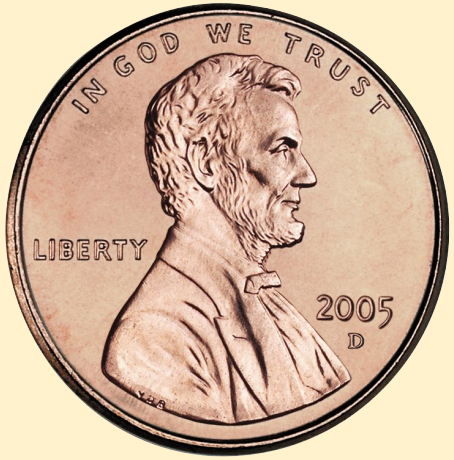


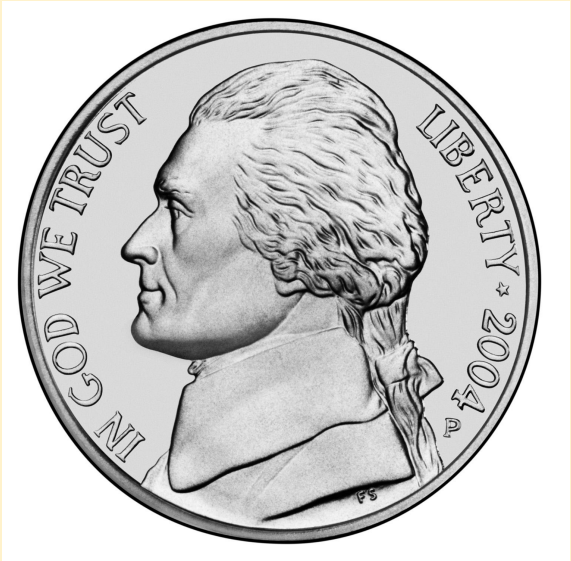


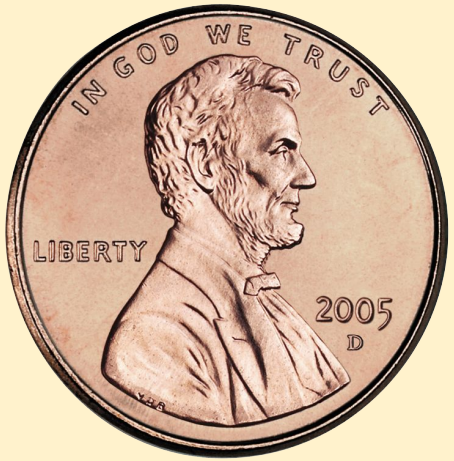


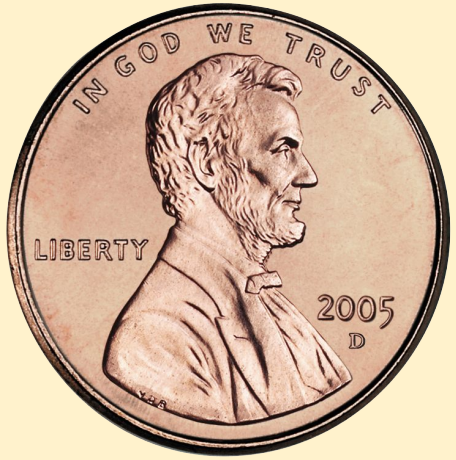


**9 cents**

SLIDESMANIA.COM

# Practice...

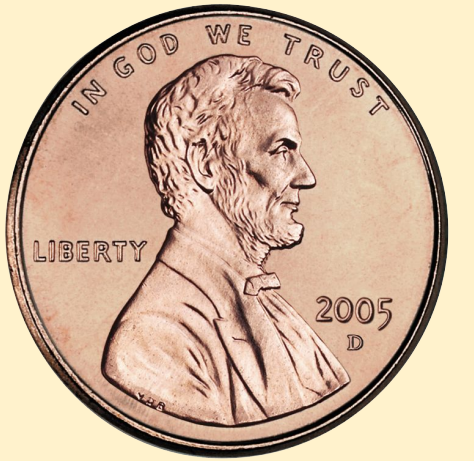

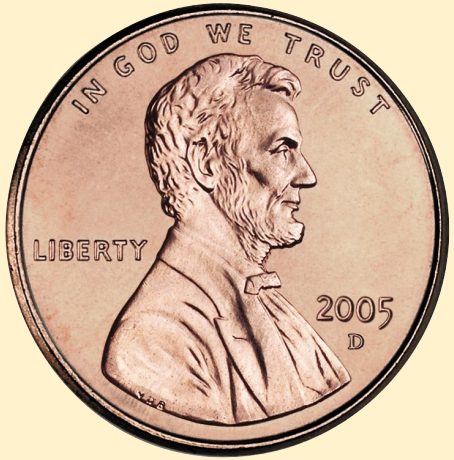

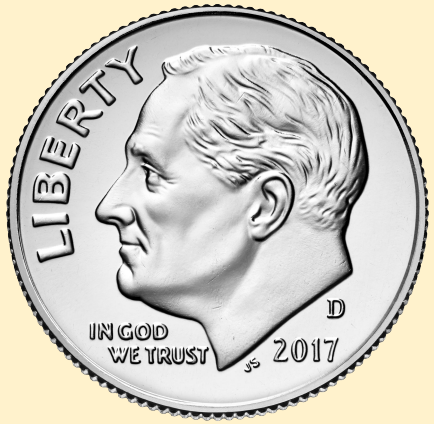

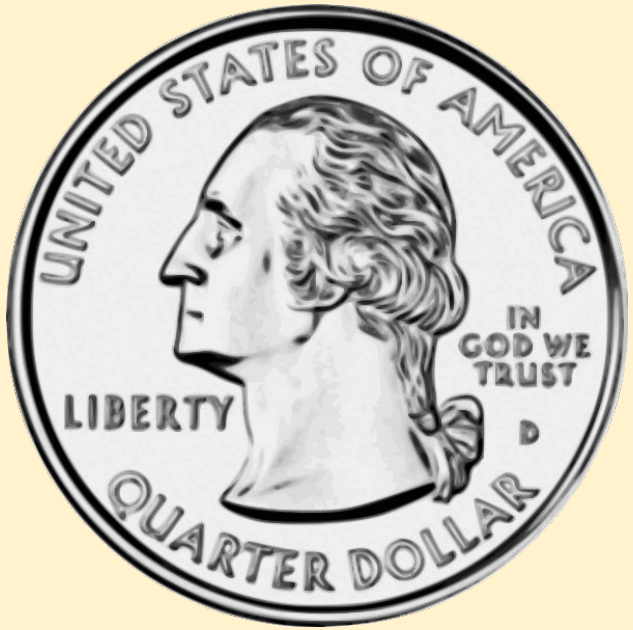

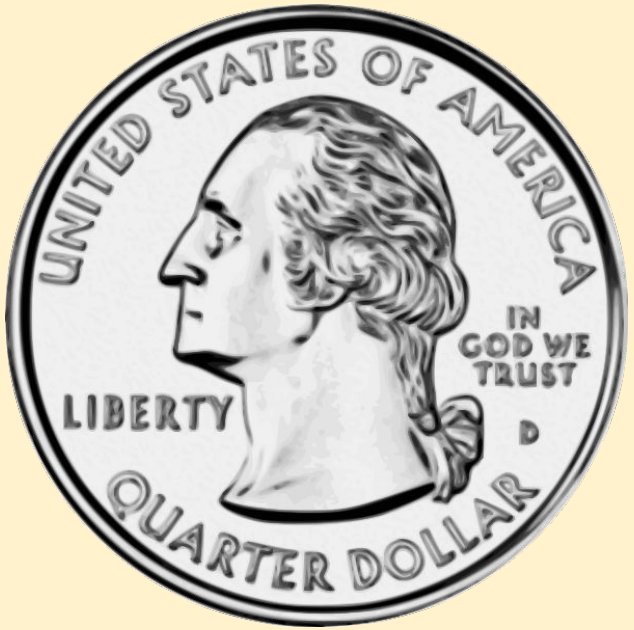

# How Much money is there?

**62 cents**

SLIDESMANIA.COM

# Practice...

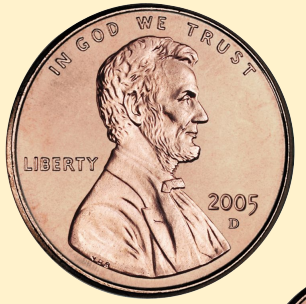

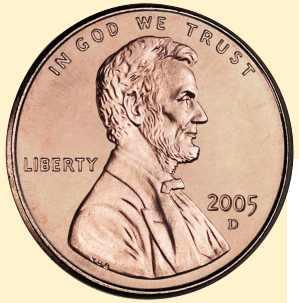

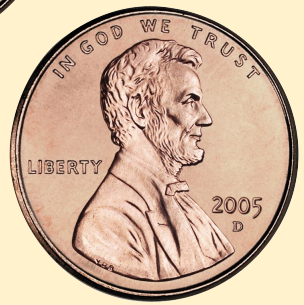

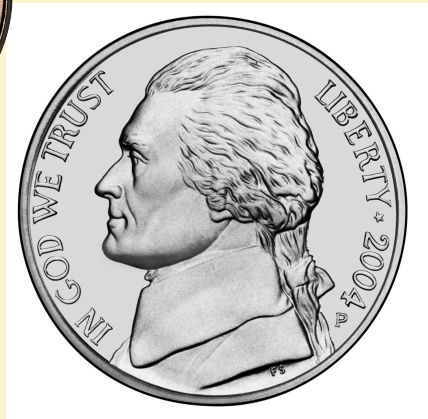

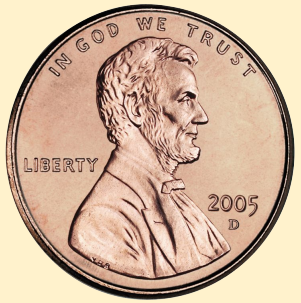

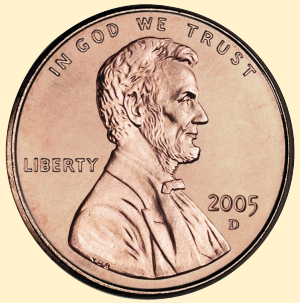

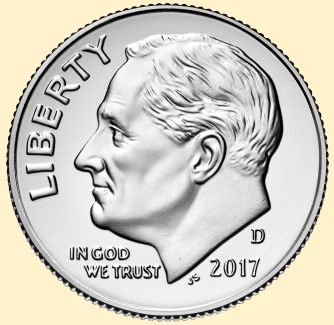

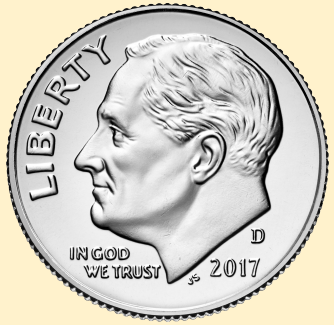

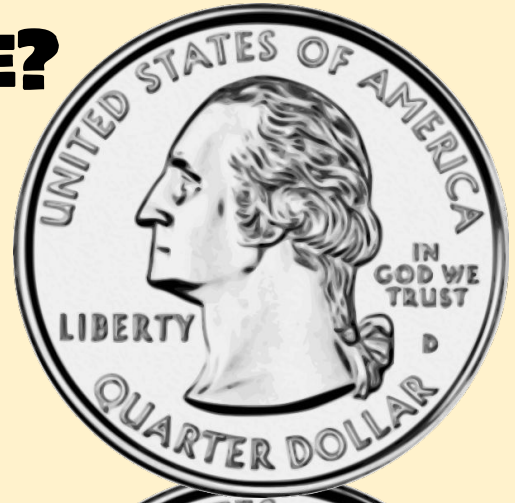

# How Much money is there?

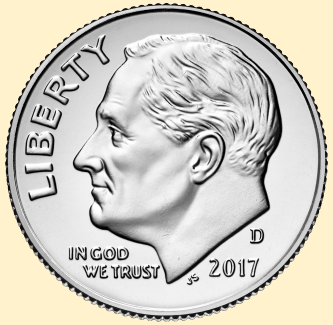


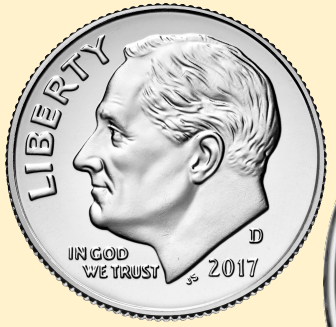


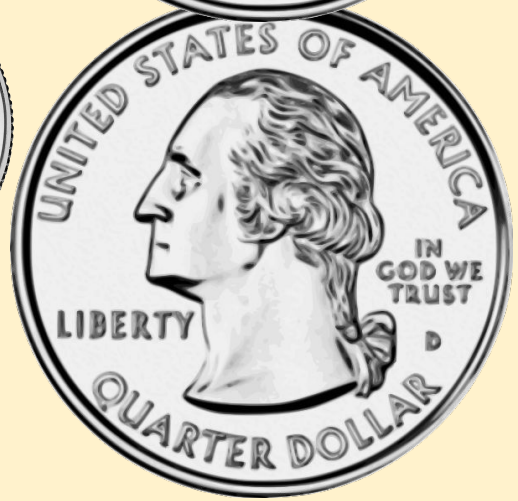


## 100 cents or

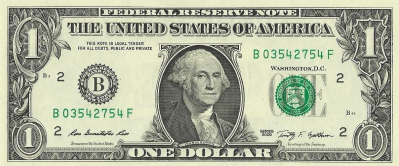


## 1 Dollar

SLIDESMANIA.COM

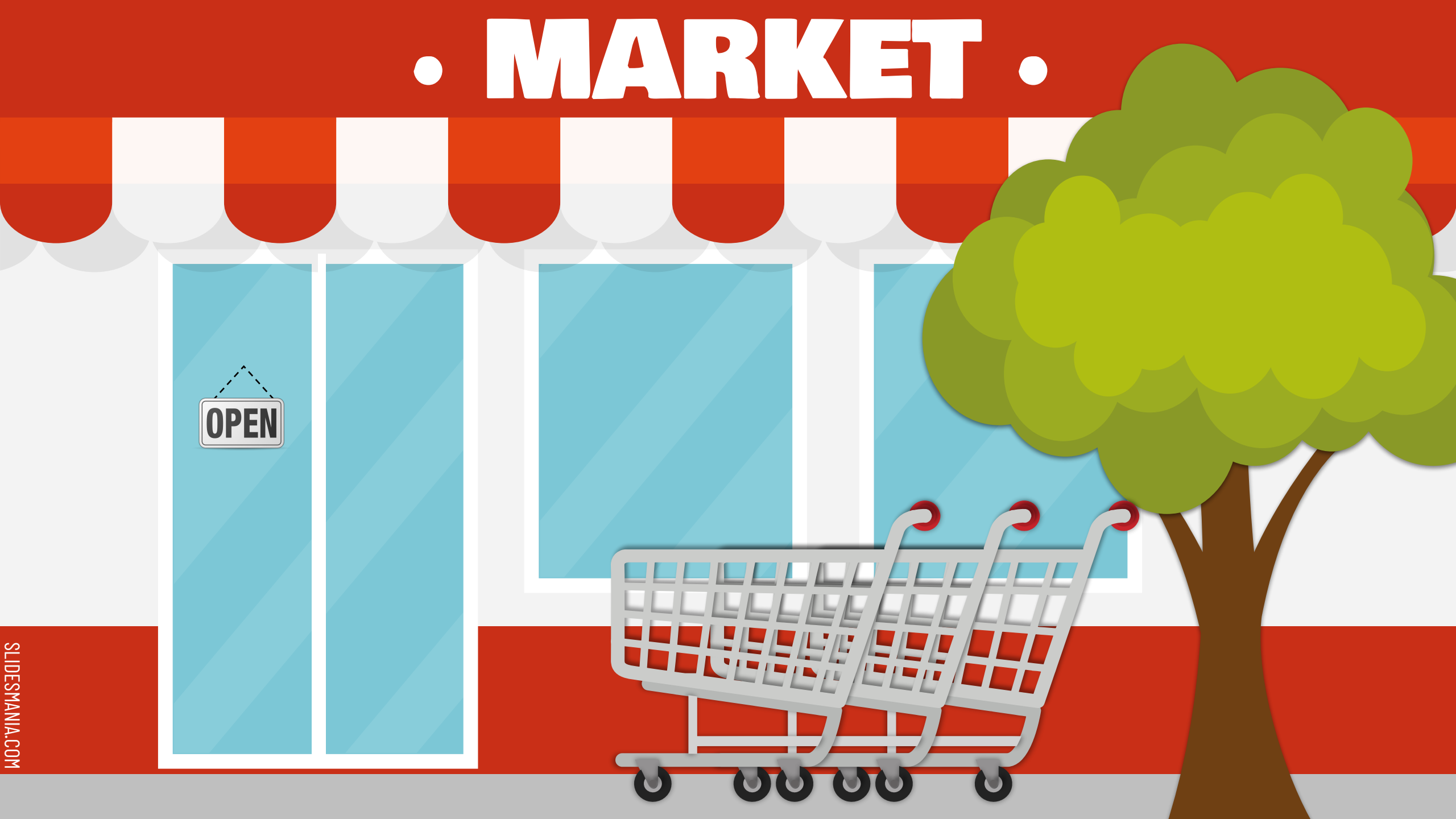


SLIDESMANIA.COM

# Drag the items into the cart.

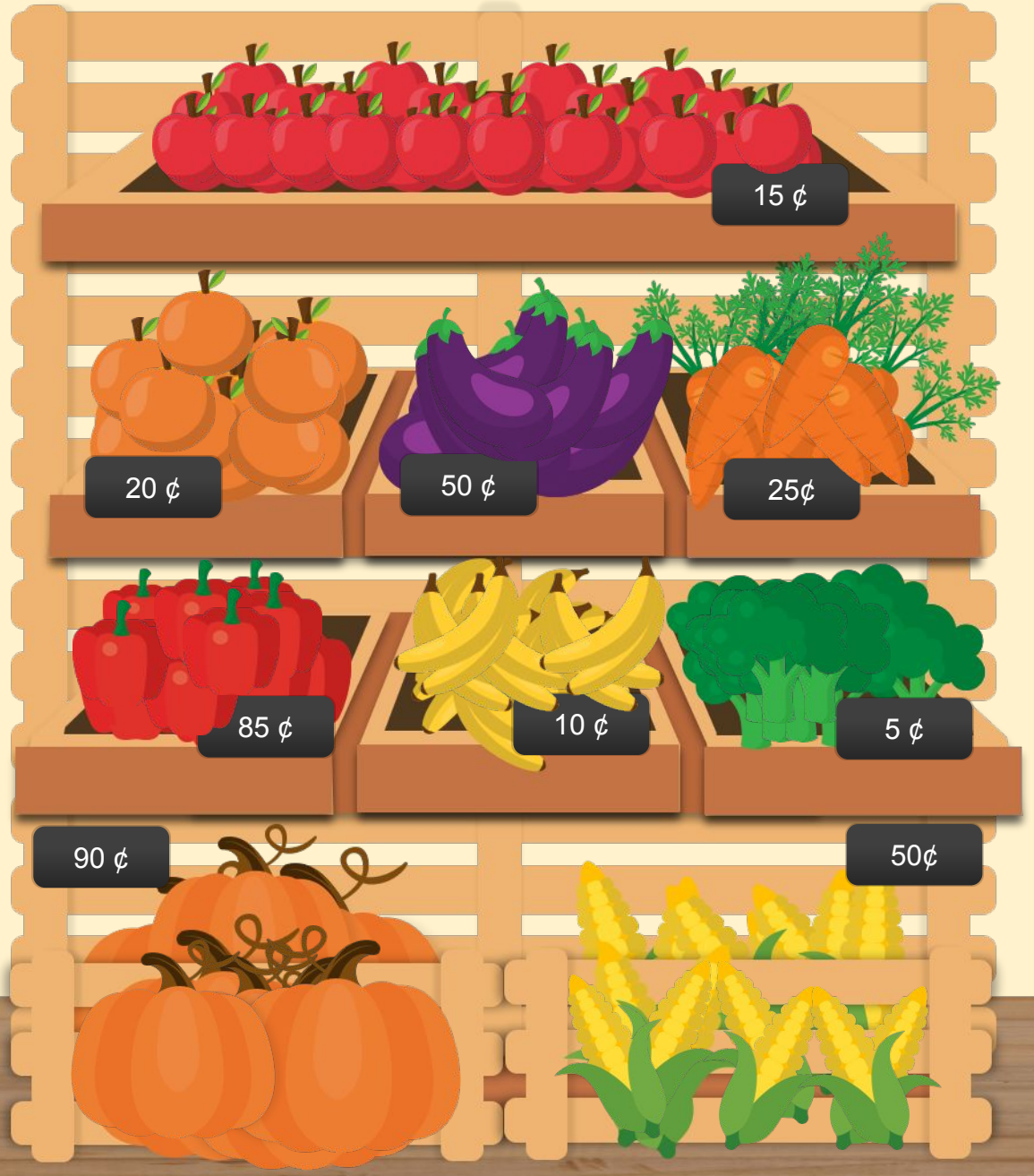


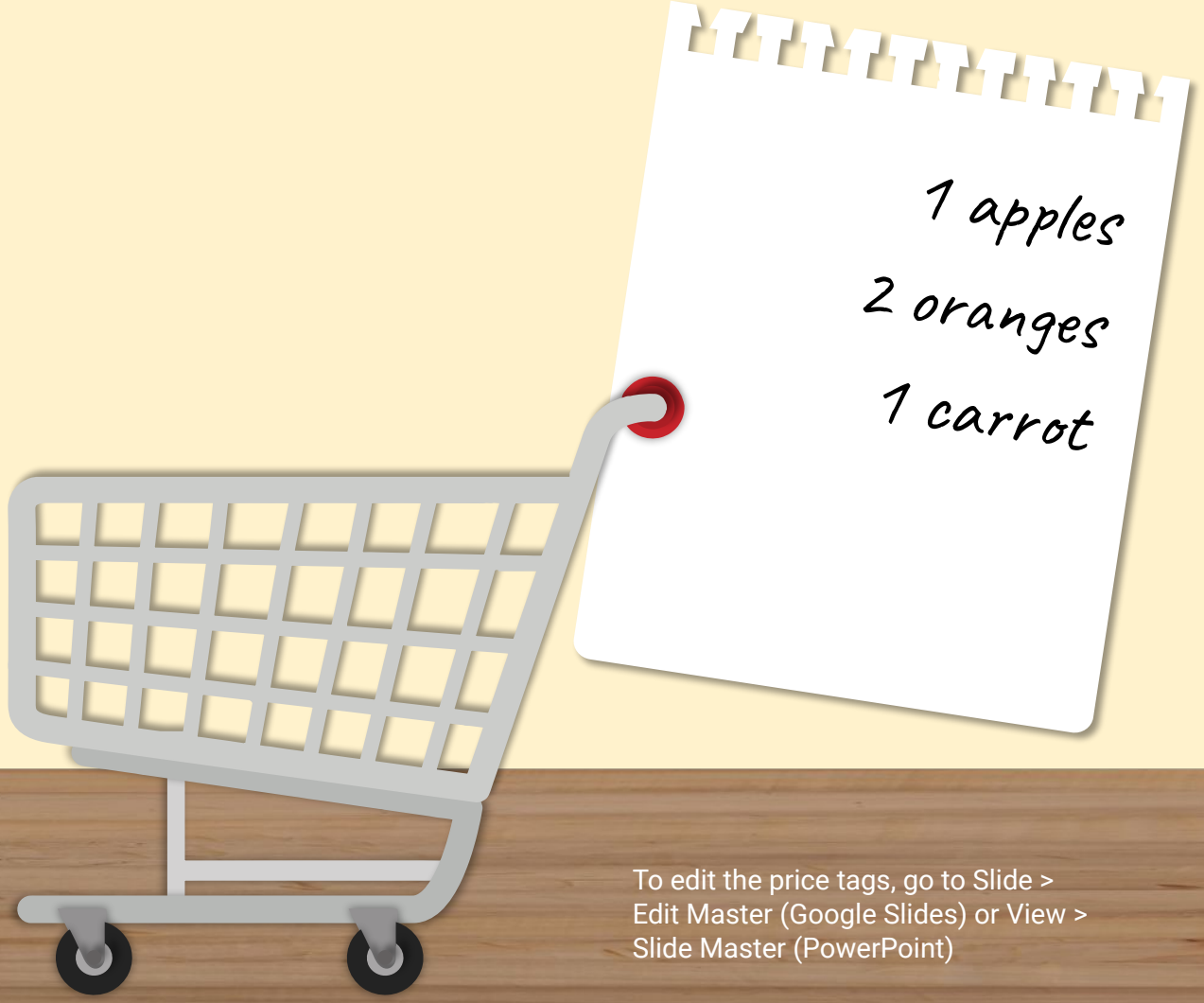


To edit the price tags, go to Slide > Edit Master (Google Slides) or View > Slide Master (PowerPoint)

SLIDESMANIA.COM

# HOW MUCH IS IT?

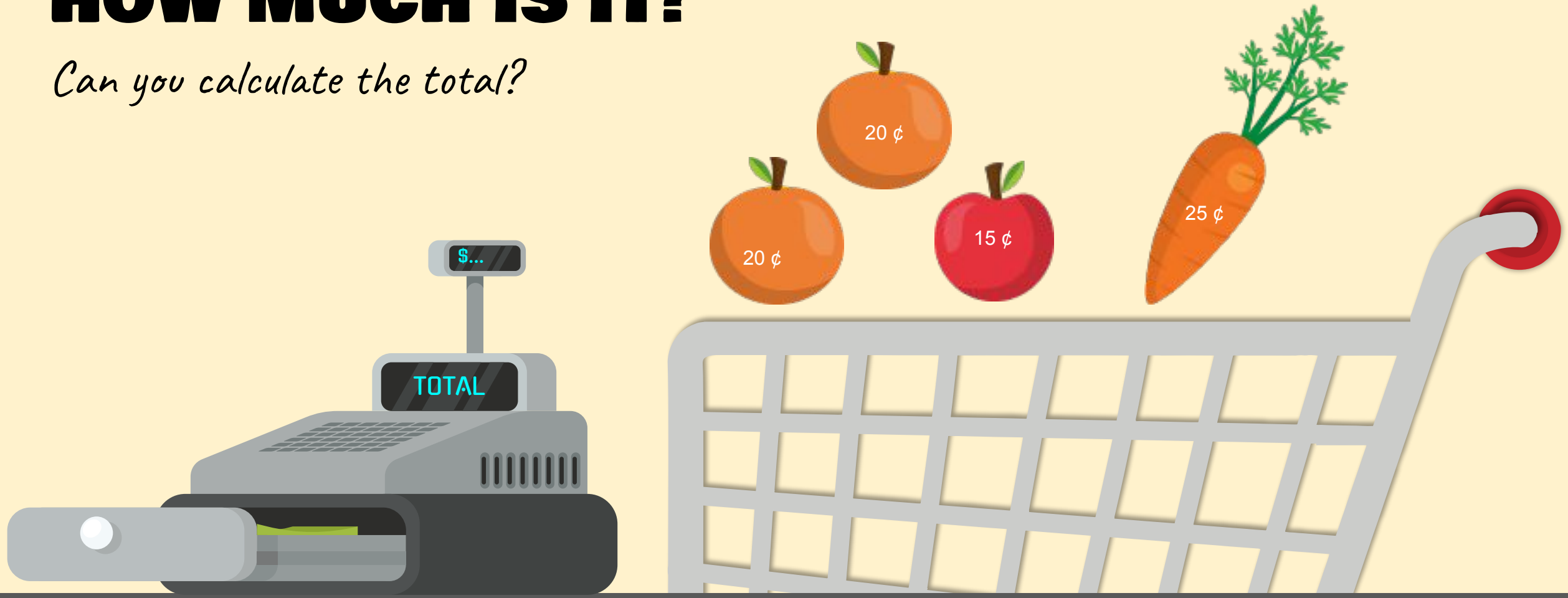

*Can you calculate the total?*

80¢

SLIDESMANIA.COM

# Time to pay!

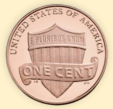


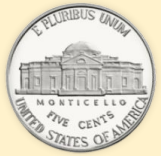


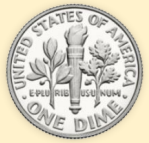


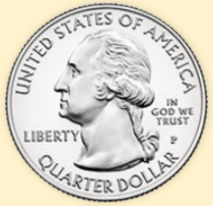


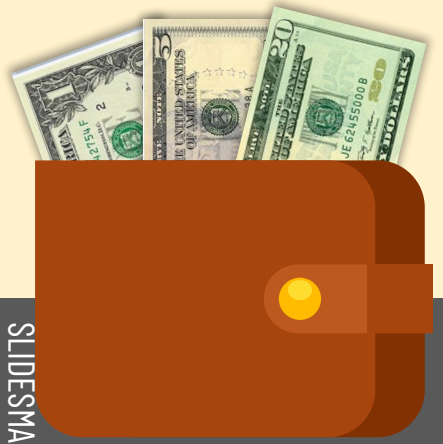

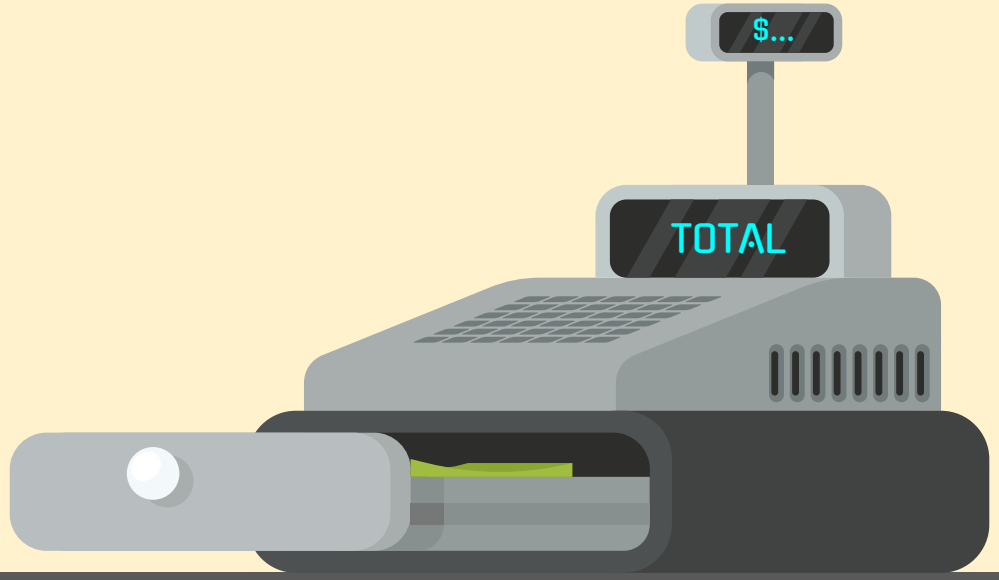


80¢

SLIDESMANIA.COM

# Drag the items into the cart.

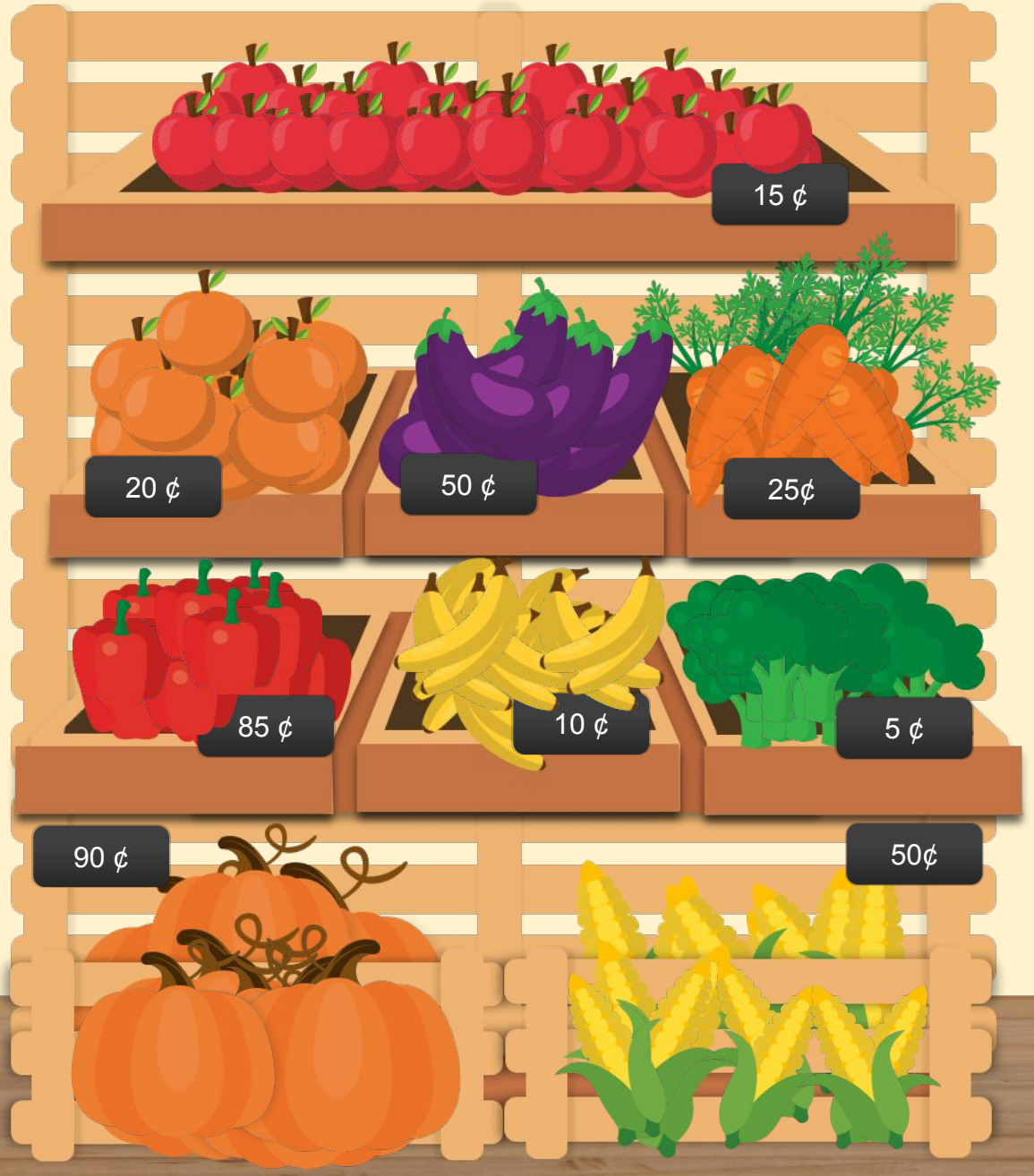


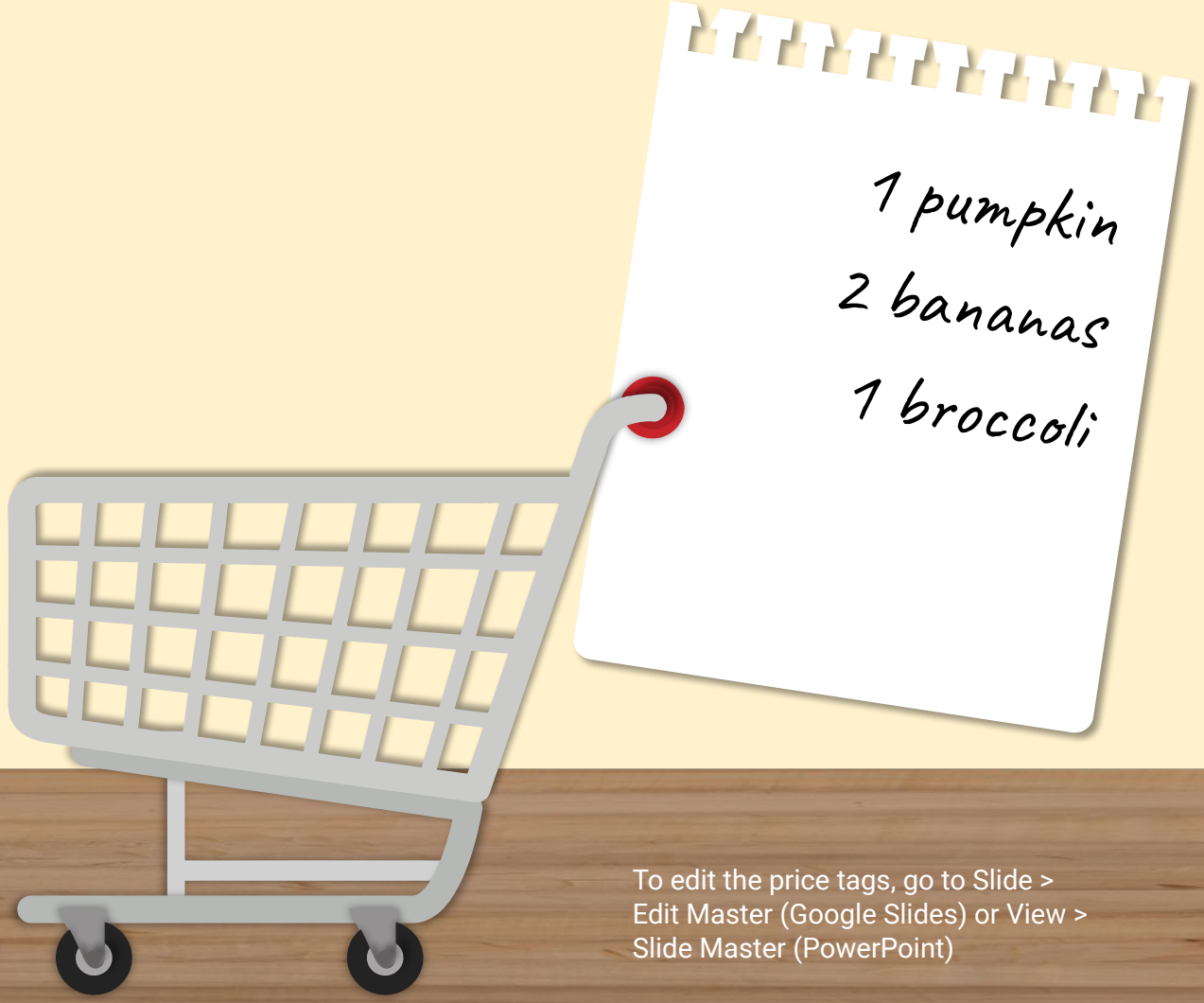


To edit the price tags, go to Slide > Edit Master (Google Slides) or View > Slide Master (PowerPoint)

SLIDESMANIA.COM

# HOW MUCH IS IT?

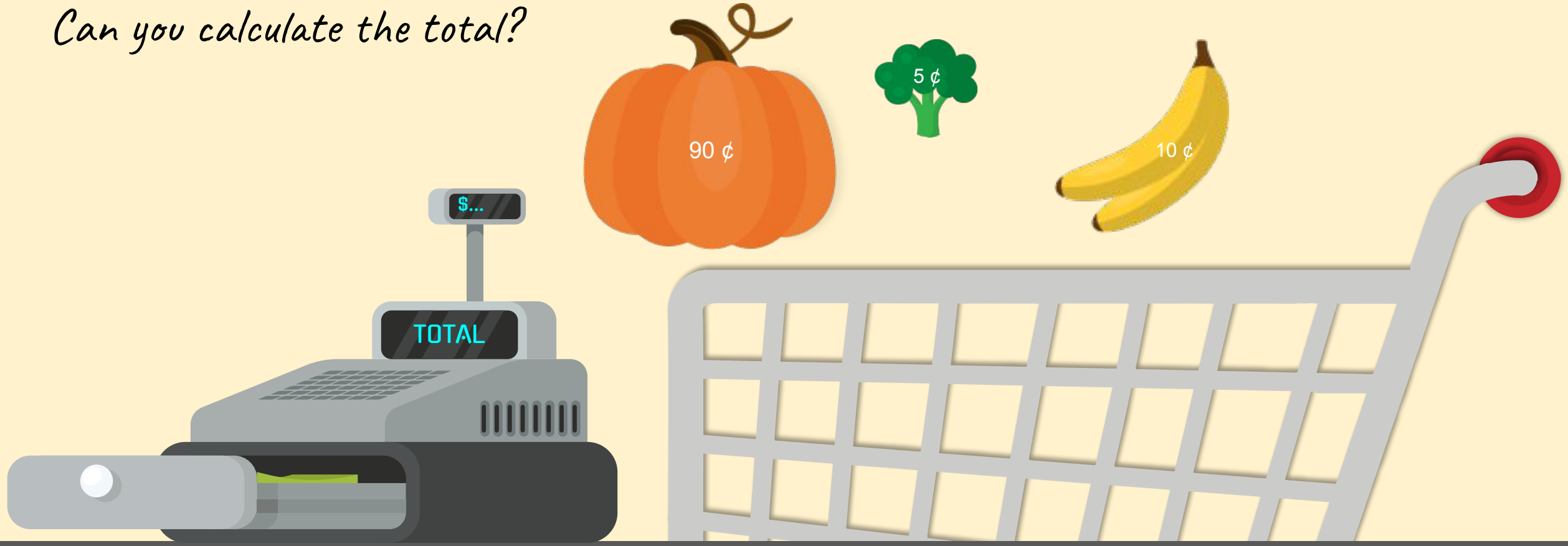

*Can you calculate the total?*

$1.15

SLIDESMANIA.COM

# Time to pay!

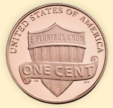


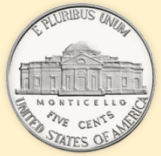


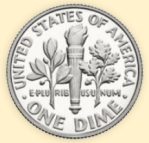


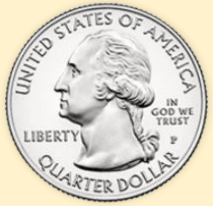


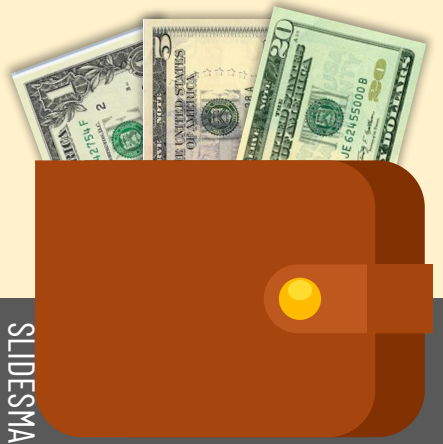

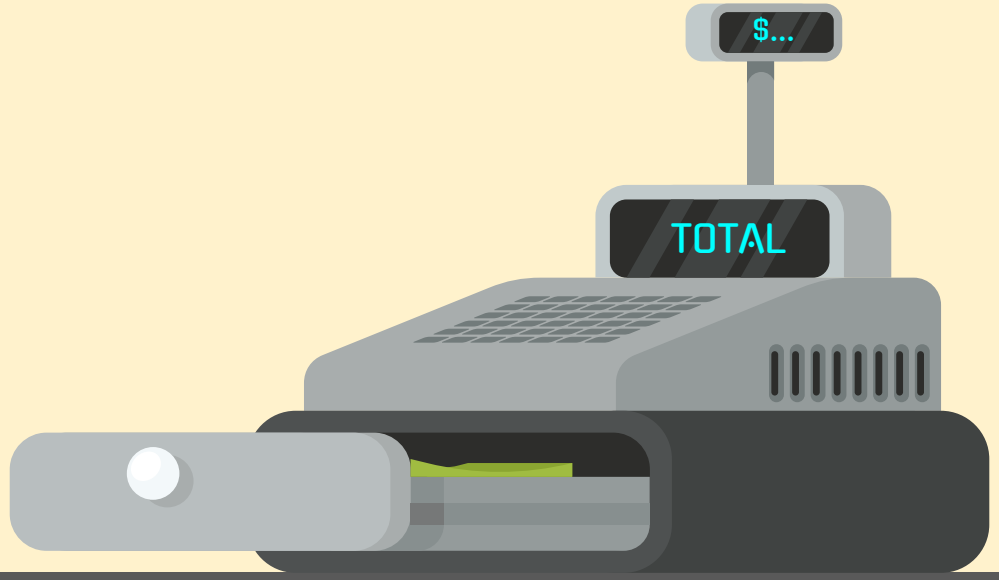


$1.15

SLIDESMANIA.COM

# Wrap-Up Question

Bob has 25 cents. Suzie gives Bob 35 cents. How much money does Bob have now?

Bob wants to buy his mom a flower that costs 27 cents. How much money does he have left?

SLIDESMANIA.COM